Exam : **920-551**

Title : GSM BTS 18000 Installation & Commissioning

Version : DEMO

1.

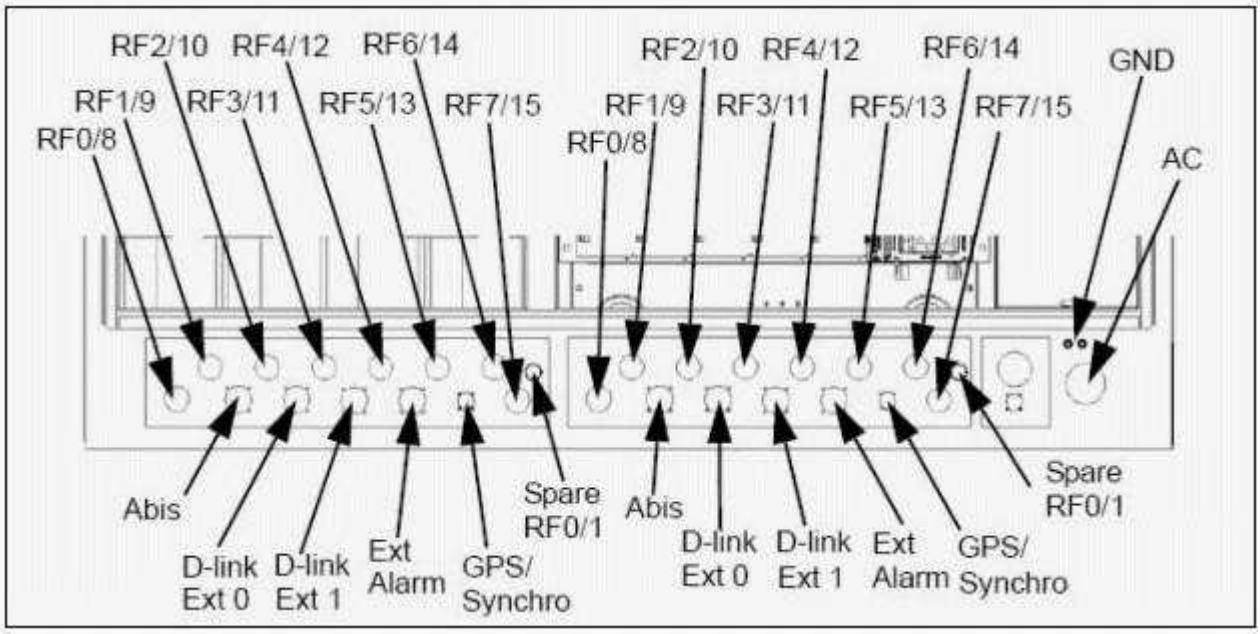

Click on the Exhibit button.

According to the exhibit, what is the maximum number of external alarm cables used to monitor the BTS environment?

A. 2

B. 3

C. 4

D. 5

Answer: A

2. In which order should the modules represented in the DDU be switched on during the procedure of powering on the GSM BTS 18020?

A. ECU, Digital/RICO, RF0, RF1

B. Digital/RICO, RF0, ECU, RF1

C. RF0, RF1, ECU, Digital/RICO

D. ECU, RF0, RF1, Digital/RICO

Answer: A

3. Click on the Exhibit button.

Using the information in the exhibit, calculate the ground resistance for a fully equipped GSM BTS

18010?

Table 1 – BTS 18010 Dimensions	
Height	1750 mm (68.9 in)
Depth	600 mm (23.6 in)
Width	600 mm (23.6 in)

Table 2 – BTS 18020 Weight Fully Equipped	
BTS Type	Weight
S666	335.2Kg (739lb)

A. 604kg/m

B. 725kg/m

C. 800kg/m

D. 931kg/m

Answer: D

4.

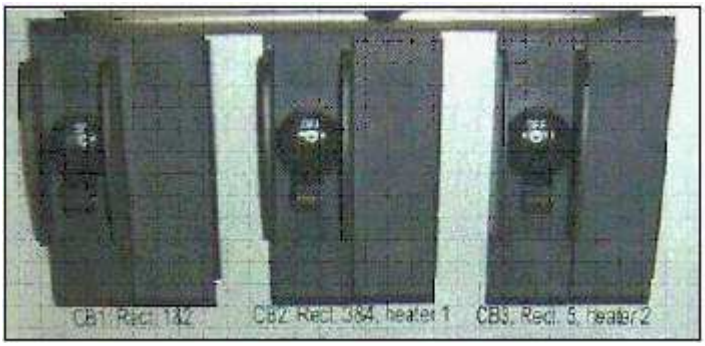

Click on the Exhibit button.

What is the effect in the BTS when the Circuit Breakers (CB), CB1 and CB3, are off?

A. Heater 1 is off.

B. Rectifiers in slots 1-2 are off.

C. The entire heating system is off.

D. Only rectifiers 3 and 4 are operational.

Answer: D

5.

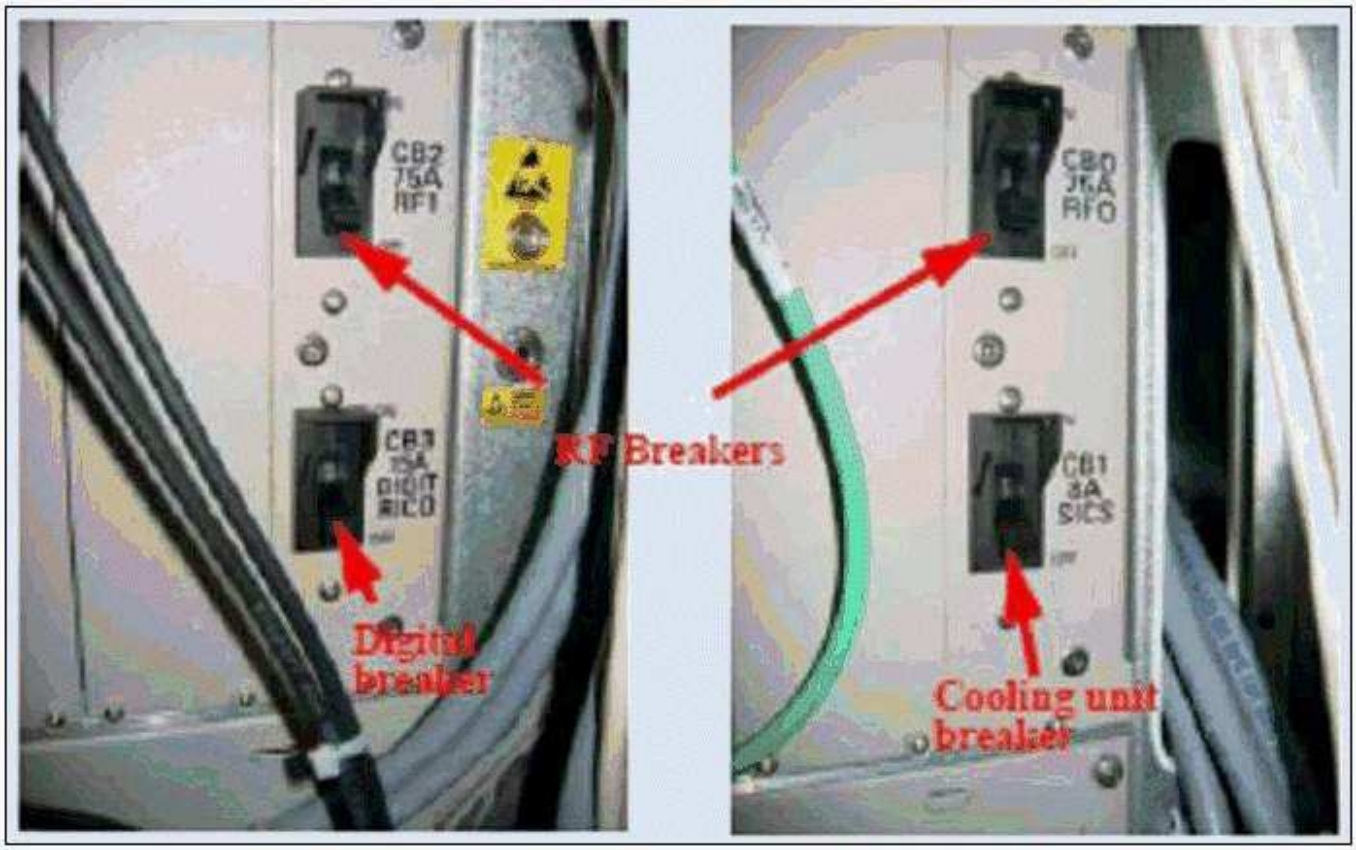

Click on the Exhibit button.

In which order should the Circuit Breakers (CBs) in the exhibit be switched on when powering on the GSM BTS 18010?

A. CB0 / CB1 / CB2 / CB3

B. CB1 / CB0 / CB2 / CB3

C. CB1 / CB3 / CB0 / CB2

D. CB3 / CB1 / CB0 / CB2

Answer: C

6. Why is the GSM BTS 18020 secured on the Nortel plinth?

A. in case of seismic activity

B. in case of greenfield installation

C. in case of BTS S8000 swap

D. in case of roof terrace installation

Answer: C

7. How is the GSM BTS 18020 secured to the floor?

A. with two M10 bolts

B. with two M12 bolts

C. with four M10 bolts

D. with four M12 bolts

Answer: C

8. What is the operational state when the PCMx LED is red?

A. PCM ok

B. PCM NOK C.

Synchro ok D.

PCM in Test

Answer: B

9. What is the operational state when the Abis LED is blinking?

A. level 2 is ok

B. no level 2 with the BSC

C. downloading in progress

D. software downloading failure

Answer: C

10.

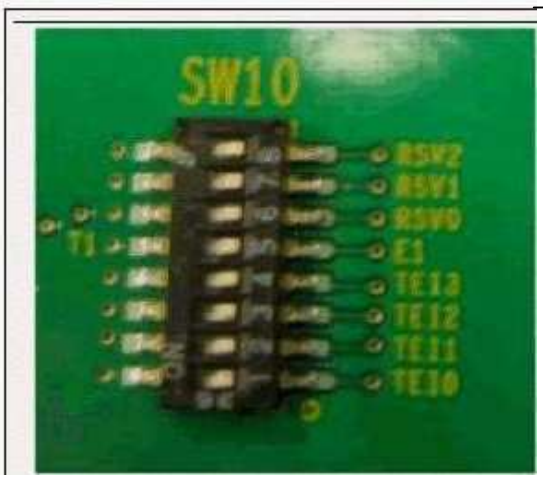

Click on the Exhibit button.

According to the exhibit, what is the value of the TEI?

Telt3J	TtE1(2	Tel	TSI[O	L!In& B!!/11d-Out
Qff	C:.	OFF	QfF	a
Ofl'	C.--.	Off	O\)1	I
Off	*OYF*	ON	Ofl'	2
Ofl'	OU·	ON	O.,,.	3
Off	ON	OFF	Off	II
Off	01>1	OFF	o:M	5
CFF	O.N	ON	OFF	5
CFF	(lol{	·ON	ON	7
ON	O:fiF	OFF	OFF	a
Otl	01	OFF	ON	g

A.O

B. 1

C.2

D.3

Answer: A

Trying our product !

★ **100%** Guaranteed Success

★ **100%** Money Back Guarantee

★ **365 Days** Free Update

★ **Instant Download** After Purchase

★ **24x7** Customer Support

★ Average **99.9%** Success Rate

★ More than **69,000** Satisfied Customers Worldwide

★ Multi-Platform capabilities - **Windows, Mac, Android, iPhone, iPod, iPad, Kindle**

Need Help

Please provide as much detail as possible so we can best assist you.

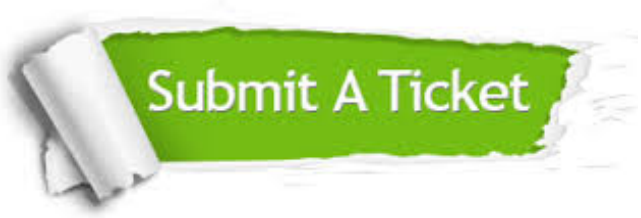

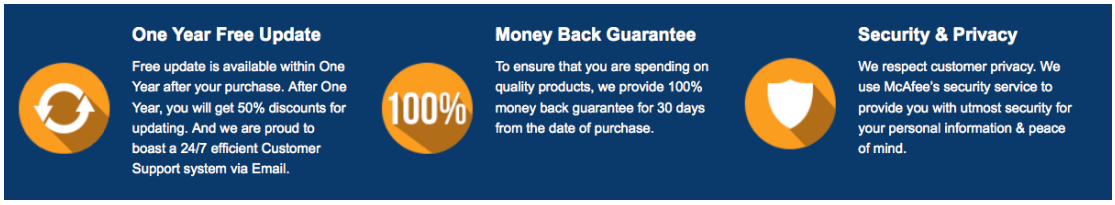

To update a previously submitted ticket:

Guarantee & Policy | Privacy & Policy | Terms & Conditions

Any charges made through this site will appear as Global Simulators Limited.
All trademarks are the property of their respective owners.

Copyright © 2004-2014, All Rights Reserved.