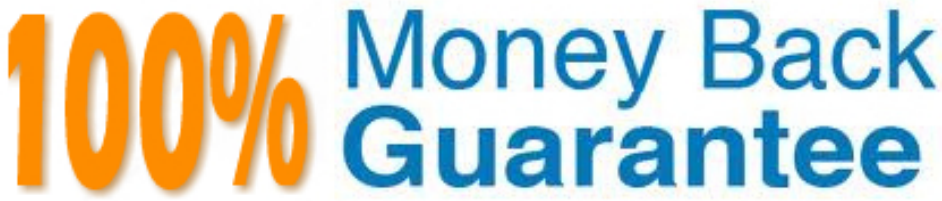

Vendor: OMG

Exam Code: UM0-200

Exam Name: Omg-Certified uml professional intermediate exam

Version: Demo

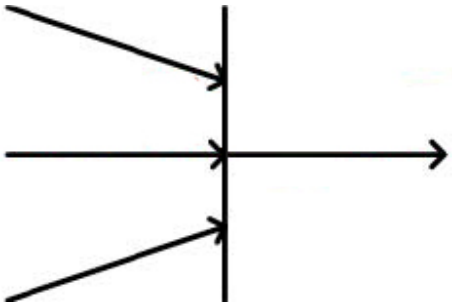

QUESTION 1
In the exhibit, if the incoming arrows provide three control values, how many control values are provided to the outgoing arrow?
Exhibit:

A. none
B. one
C. two
D. three

Answer: B

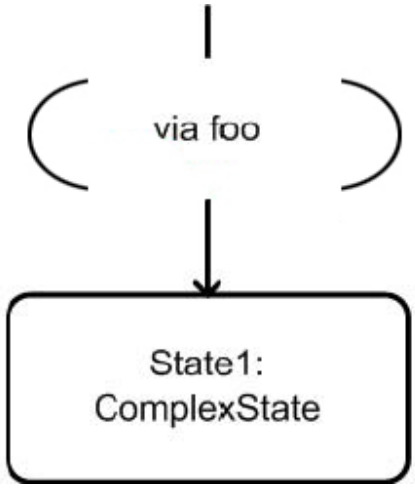

QUESTION 2
What does via foo in the exhibit designate?
Exhibit:

A. the sending of a foo message on the transition
B. transient pseudostate named foo
C. a transition terminating on the foo entry point
D. a Boolean guard equal to the logical value of foo
E. an action foo associated with the transition

Answer: C

QUESTION 3
Assume component A provides an interface P and requires an interface R. In order for a component B to be substituted for component A, what must be true?

A. The interface that B requires must be type conformant with respect to the interface that A provides.
B. The interface that B requires must be type conformant with respect to the interface that A requires, and the interface that B provides must be type conformant with respect to the interface that A provides.
C. The interface that A requires must be type conformant with respect to the interface that B provides.
D. Components must be related to each other via a dependency.

Answer: B

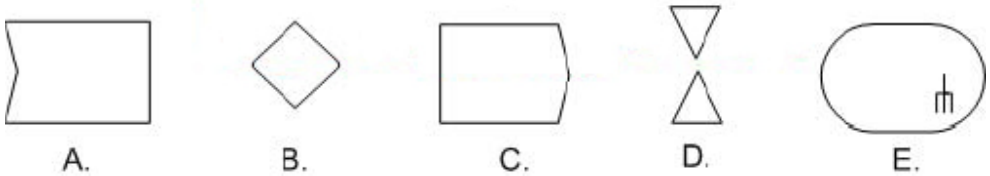

QUESTION 4
What symbol depicts a CallBehaviorAction?
Exhibit:

A. A
B. B
C. C
D. D
E. E

Answer: E

QUESTION 5
What situation results from performing a CreateObjectAction on an abstract class?

A. undefined behavior
B. arbitrary object of one of its subclasses being created
C. exception being raised
D. error log entry being created
E. object of the specified class being created

Answer: A

QUESTION 6
What is NOT true about a roles and role bindings?

A. A role binding is an association.
B. A role binding maps a connectable element to a role in a collaboration occurrence.
C. The same object may play roles in multiple collaborations.
D. A role typed by an interface specifies a set of features required by a participant in a collaboration.
E. The same connectable element may be bound to multiple roles in a single collaboration occurrence.

Answer: A

QUESTION 7
What is implied when a transition terminates on the outer border of a composite state that has an initial and a history pseudostate?

A. The outgoing transition from the final pseudostate is taken.
B. The state is not entered.
C. The outgoing transition from the initial pseudostate is taken.
D. The outgoing transition from the history pseudostate is taken.

Answer: C

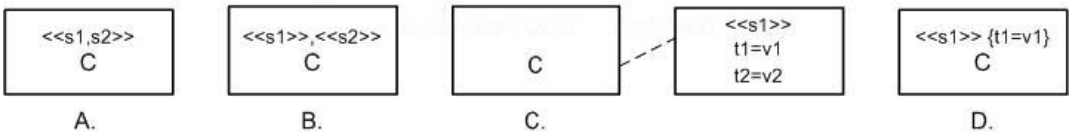

QUESTION 8
What stereotype notation is NOT correct?
Exhibit:

A. A
B. B
C. C
D. D

Answer: D.

QUESTION 9
In a state machine, what is true for a "do" activity of a state?

A. starts executing when the state is entered
B. specifies a condition that must always be true when the state is active
C. can only appear in a composite state
D. executes repeatedly as long as the state is active
E. is equivalent to an entry action of a state

Answer: A

QUESTION 10
What is the notation for gates?

A. circular disc at the interaction frame
B. small arrow either into or out from the fragment frame
C. point on the fragment frame with an optional name
D. small rectangle on the fragment frame with associated name

Answer: C

QUESTION 11
What represents the deployment target of a deployed artifact?

A. the location of the deployed artifact
B. a shared aggregation relationship
C. a node instance, but never a property instance
D. the deployed artifact's output data stream

Answer: A

QUESTION 12
Which is true of a provided interface associated with a port?

A. identifies the services that the object owning the port expects of objects connected via that port
B. represents an interface that must be defined within the classifier that owns the port
C. represents an interface that must be defined in the same package in which the classifier owning the port is defined
D. identifies the services that the object owning the port can offer to other objects connected via that port

Answer: D

QUESTION 13
Which list contains only connectable elements?

A. behavior, connector end, and port
B. behavior, port and property
C. port and connector end
D. connector end, port and part
E. property, port, and parameter

Answer: E

QUESTION 14
What situation results from performing a CreateObjectAction on an abstract class?

A. arbitrary object of one of its subclasses being created
B. object of the specified class being created
C. undefined behavior
D. error log entry being created
E. exception being raised

Answer: C

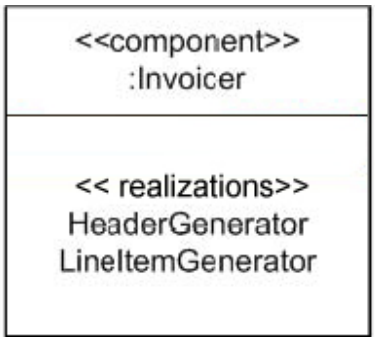

QUESTION 15
What most accurately describes the semantics modeled by the exhibit?
Exhibit:

A. HeaderGenerator and LineItemGenerator are Invoicer ports.
B. An Invoicer component is composed of a HeaderGenerator component and a LineItemGenerator component.
C. HeaderGenerator and LineItemGenerator realize Invoicer.
D. Invoicer realizes HeaderGenerator and LineItemGenerator.

Answer: C

QUESTION 16
Where is an interaction constraint placed?

A. either on the top of an operand or at the bottom of an operand
B. always at the top of an interaction
C. above the first event within an interaction operand
D. directly outside the combined fragment

Answer: C

QUESTION 17
What does a run-to-completion processing for state machines mean?

A. No other event will be processed until the current event is fully processed.
B. The thread executing the state machine cannot be pre-empted by the scheduler.
C. The executions of orthogonal regions are serialized.
D. Interrupts are disabled while the state machine is running.

Answer: A

QUESTION 18
What situation results from an ApplyFunctionAction?

A. reads objects and produces output values
B. produces output values
C. writes objects and produces output values
D. reads objects, write objects, and produces output values
E. performs any set of UML actions

Answer: B

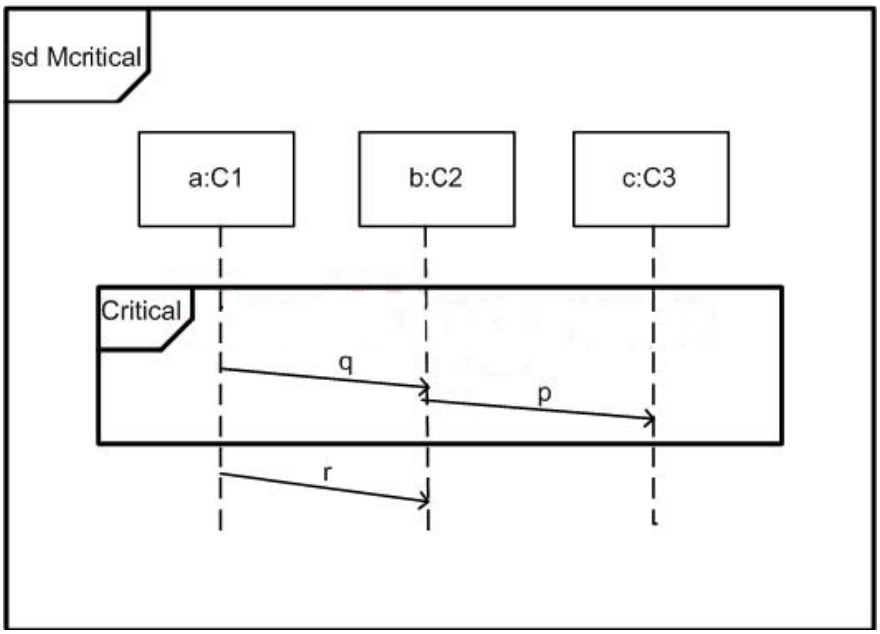

QUESTION 19
In the exhibit, what is true for Mcritical?
Exhibit:

A. r can be sent whenever p has been sent.
B. Whenever q and p have been sent, r can be sent.
C. There are legal traces according to Mcritical where r is absent.
D. The reception of p must precede sending of r.

Answer: D

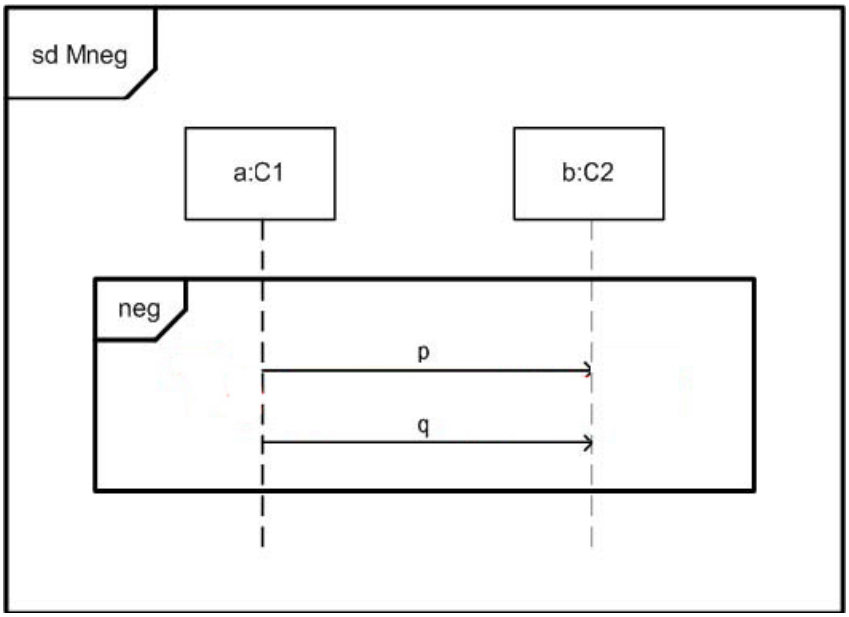

QUESTION 20
Assume that !p means sending message p and ?p receiving it. In the exhibit, what is true about Mneg?
Exhibit:

A. <!p, !q, ?p, ?q> is an invalid trace according to Mneg.
B. Neither p nor q should be sent between a and b.
C. p and q should not be sent concurrently from a to b.
D. <!p, ?q, ?p, !q> is an invalid trace according to Mneg.

Answer: A

QUESTION 21
What is true of a completion transition?

A. is executed when the state machine is terminated
B. is only triggered by a completion event
C. has no trigger defined
D. is executed when the final state is reached

Answer: B

QUESTION 22
What is the meaning of a required extension?

A. An instance of the extending stereotype must always be linked to an instance of the extended metaclass.
B. This extension has a higher priority than the other defined in the same profile.
C. An instance of the extending stereotype must never be linked to an instance of the extended metaclass.

D. The extension must be applied at least once in a model.

Answer: A

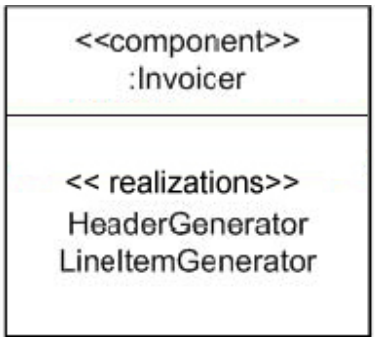

QUESTION 23
What most accurately describes the semantics modeled by the exhibit?
Exhibit:

A. HeaderGenerator and LineItemGenerator realize Invoicer.
B. An Invoicer component is composed of a HeaderGenerator component and a LineItemGenerator component.
C. Invoicer realizes HeaderGenerator and LineItemGenerator.
D. HeaderGenerator and LineItemGenerator are Invoicer ports.

Answer: A

QUESTION 24
What is true about a pseudostate?

A. a state that can be specialized for different purposes
B. a state entry or exit point
C. a specification of a potential state
D. not a state but a vertex

Answer: D

QUESTION 25
A protocol state machine can be used to describe which aspect of a component?

A. internals of a component
B. signal flow among connectors
C. external contract of a component
D. configuration of an assembly

Answer: C

QUESTION 26
What is NOT a valid VariableAction?

A. RemoveVariableValueAction
B. AddVariableValueAction
C. ClearVariableAction
D. ReadVariableAction
E. SetVariableAction

Answer: E

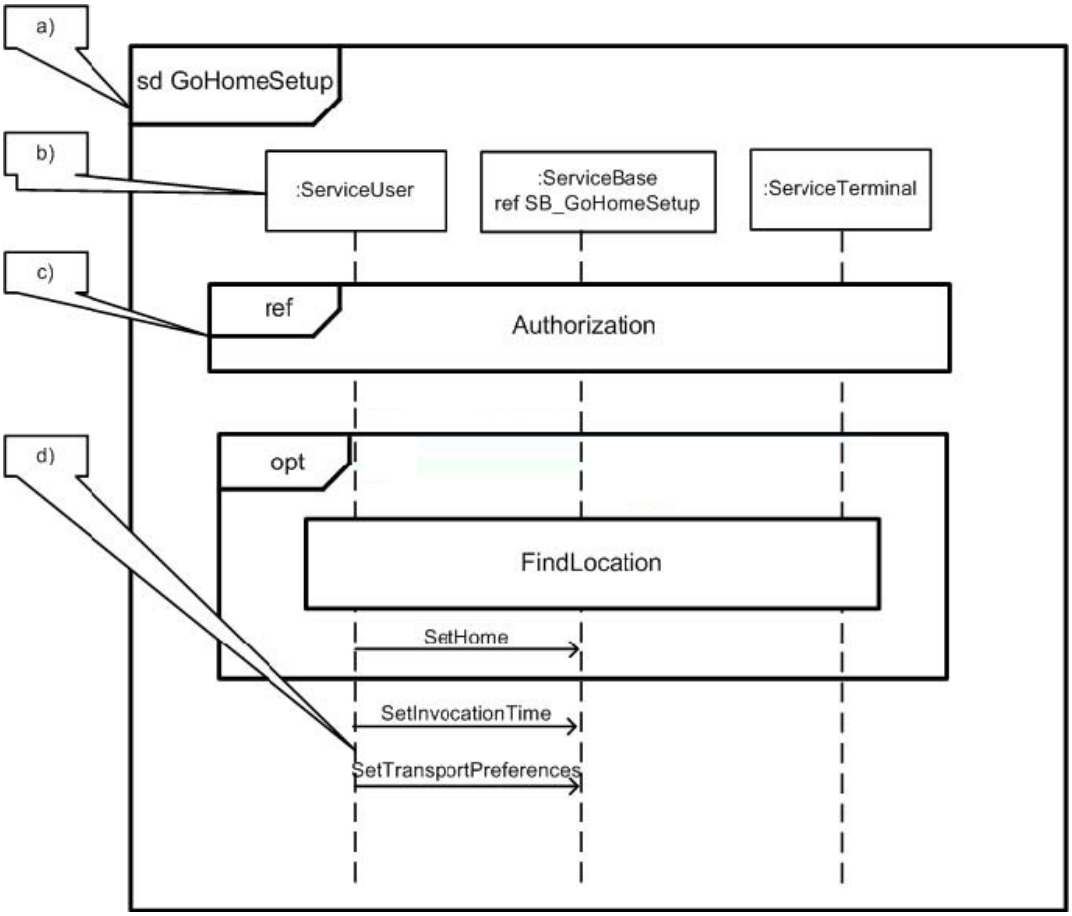

QUESTION 27
In the exhibit, what represents an interaction occurrence?
Exhibit:

A. A
B. B
C. C
D. D

Answer: C

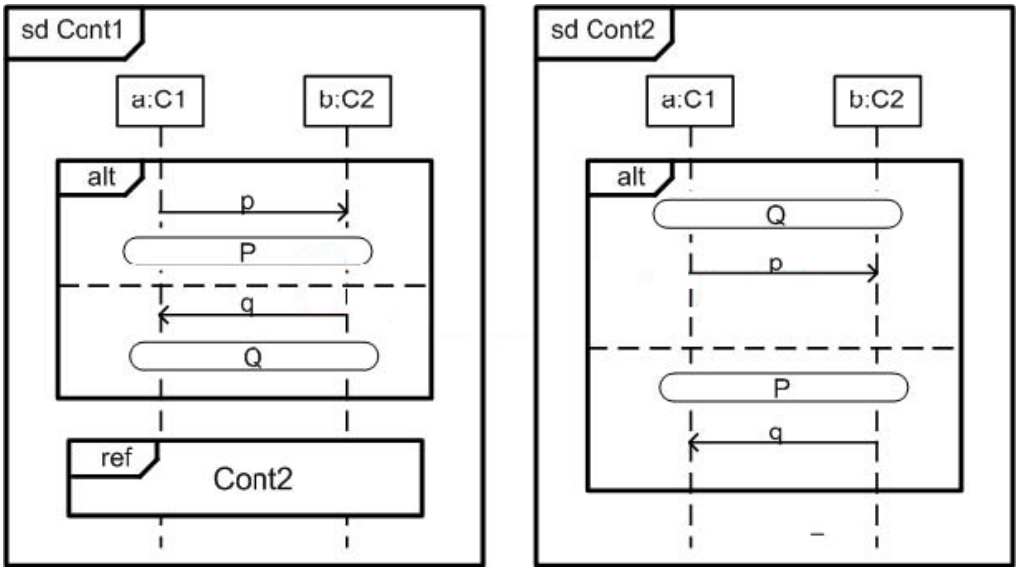

QUESTION 28
In the exhibit, what are the valid traces for Cont1?
Exhibit:

A. either two p messages or two q messages
B. either p followed by q or q followed by p
C. only a p message followed by a q message
D. any combination of two p messages and two q messages

Answer: B

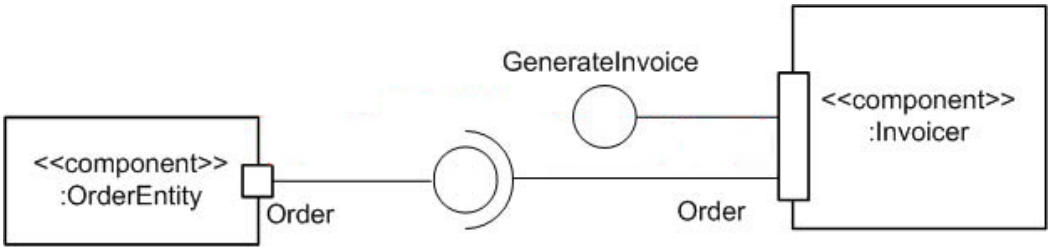

QUESTION 29
What best describes the semantics modeled by the exhibit?
Exhibit:

A. The OrderEntity component is part of the internals of the Invoicer component.
B. The Invoicer has a complex connector that connects the GenerateInvoice interface with the Order interface.
C. This is an illegal diagram.
D. The Invoicer has a complex port that provides the interface GenerateInvoice and requires the interface Order.

Answer: D

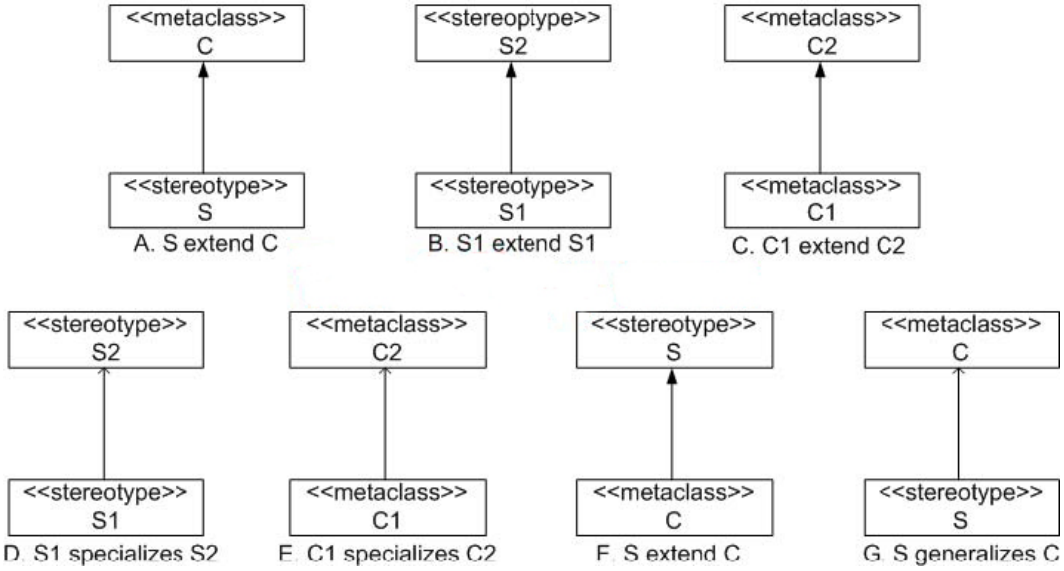

QUESTION 30
Which figures are correct models for extension and generalization/specialization?
(Choose three)
Exhibit:

A. A
B. B
C. C
D. D
E. E
F. F
G. G

Answer: A.D.E

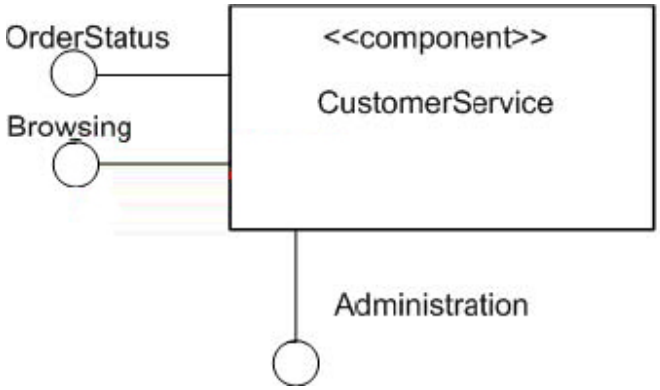

QUESTION 31
Refer to the exhibit. What is the significance of the fact that the Administration interface symbol extends downward rather than leftward?
Exhibit:

A. The interface is the primary provided interface for the component.
B. The interface is not publicly visible on the component.
C. There is no significance.
D. The interface is the primary interface for the component.
E. The interface cannot be provided via a port.
F. The interface does not require a delegation connector.

Answer: C

QUESTION 32
To what does an internal structure of a class refer?

A. the decomposition of that class in terms of interconnected parts
B. the set of structural features of that class
C. the inheritance structure of that class
D. the set of nested classifiers of that class
E. class and associations owned by that class

Answer: A

QUESTION 33
When an object invokes a ReadSelfAction, what will it retrieve?

A. attribute values for the invoking object
B. invoking object
C. attribute values and links for the invoking object
D. class name of the invoking object
E. name of the invoking activity

Answer: D

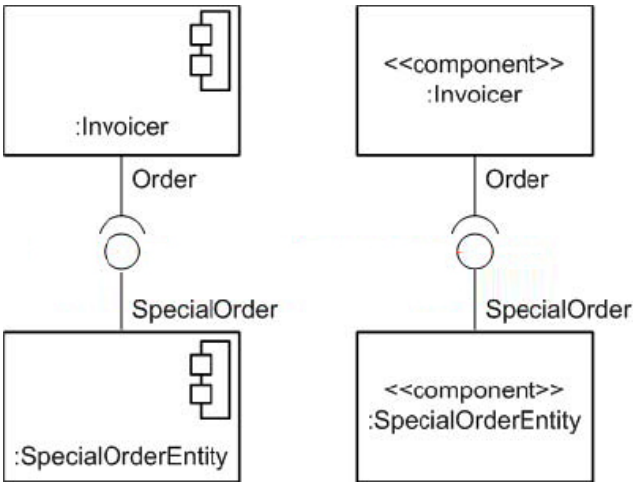

QUESTION 34
What is the semantic difference between the two figures in the exhibit?
Exhibit:

A. One is a white-box view, while the other is a black-box view.
B. One is a deployment diagram, while the other is a class diagram.
C. There is no semantic difference.
D. One is a UML 2.0 diagram, while other is a UML 1.5 diagram.

Answer: C

QUESTION 35
What kind of relationship is an extension in UML 2.0?

A. generalization
B. dependency
C. association
D. reification

Answer: C

QUESTION 36
What is true about guards on interaction operands?

A. should not refer to any dynamic variables, i.e., to attributes of the lifelines
B. must only cover one lifeline, namely the one lifeline having the first event occurrence of the interaction operand
C. must always cover all lifelines covered by the operand
D. must cover the same lifelines on all interaction operands within one combined fragment

Answer: B

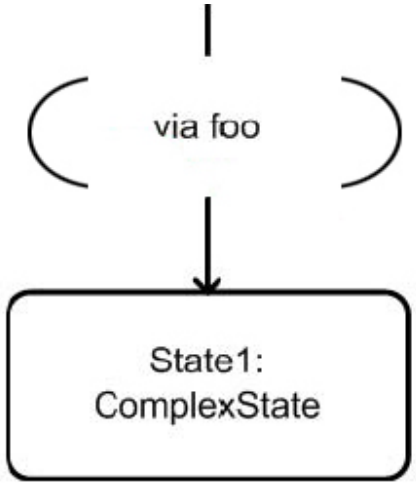

QUESTION 37
What does via foo in the exhibit designate?
Exhibit:

A. an action foo associated with the transition
B. transient pseudostate named foo
C. a transition terminating on the foo entry point
D. a Boolean guard equal to the logical value of foo
E. the sending of a foo message on the transition

Answer: C

QUESTION 38
Why are profiles NOT a first class extension mechanism?

A. They do not allow for modifying existing metamodels.
B. They do not permit customizing for domains, platforms, and methods.
C. They permit removing constraints that apply to existing metamodels.
D. They do not allow for modifying existing stereotypes.

Answer: A

QUESTION 39
What must be true for a connector to be well formed if a delegation connector delegates to more than one target port?

A. The interfaces of the target ports must have no features in common.
B. The interface of at least one of the target ports must be signature compatible with the interface that is the type of the source port.
C. The interface of each of the target ports must be signature compatible with the interface that is the type of the source port.
D. The union of the interfaces of the target ports must be signature compatible with the interface that is the type of the source port.

Answer: D

QUESTION 40
A component may legally participate in which relationship(s)?

A. associations and generalizations
B. dependencies, associations, and generalizations
C. dependencies and generalizations
D. dependencies

Answer: B

QUESTION 41
Which must be true in order to use a delegation connector to connect two components?

A. The components must be related to each other via a dependency.
B. One component must be part of the internal realization of the other component.
C. The components must have complex ports.
D. One component must be a subtype of the other.

Answer: B

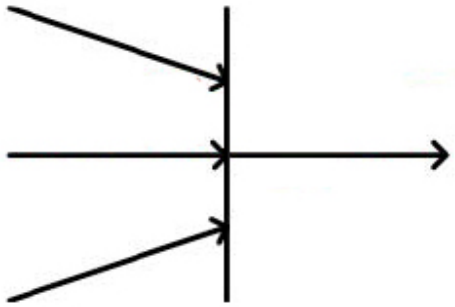

QUESTION 42
In the exhibit, if the incoming arrow provides a value, how many of the outgoing arrows will be given values?
Exhibit:

A. three
B. one
C. two
D. none

Answer: A

QUESTION 43
What will be deleted when performing a DestroyObjectAction on an object that participates in a composition association with many components?

A. component objects
B. object, all its links, and all linked objects

C. object and all its links
D. object and all its component objects
E. object

Answer: E

QUESTION 44
How can the internals of a component be presented?

A. using a complex component connector
B. in a compartment of the component box or via boxes nested within the component box
C. in a compartment of the component box or a component requires port
D. component provides port or a component requires port

Answer: B

QUESTION 45
How many bar shapes can appear in a well-defined activity diagram?

A. exactly two
B. an odd number
C. an even number
D. any number

Answer: D

QUESTION 46
What is true when deferrable triggers of a state specify triggering events?

A. are of lower priority
B. will be consumed after the state is exited
C. are ignored in that state
D. will be consumed when a state in which they are no longer deferred is reached

Answer: D

QUESTION 47
For what does an interaction operator define semantics?

A. a particular message
B. a particular combined fragment
C. a particular interaction fragment
D. a particular interaction

Answer: B

QUESTION 48
What relationships are used to wire (i.e., fully interconnect) components together so that they are interoperable?

A. realization relationships and associations
B. associations and connectors
C. dependencies and connectors
D. dependencies, connectors, and realization relationships

Answer: C

QUESTION 49
What may a profile NOT own?

A. metaclasses
B. stereotypes
C. new associations
D. associations that redefine existing associations

Answer: C

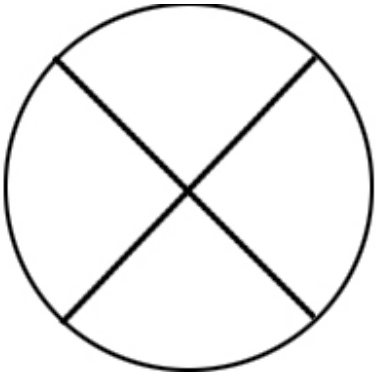

QUESTION 50
What does a circle with an X in it (as depicted in the exhibit) represent inside UML 2.0 activity diagrams?
Exhibit:

A. flow final nodes
B. merges
C. decisions
D. activity final nodes
E. forks
F. initial nodes
G. joins

Answer: A

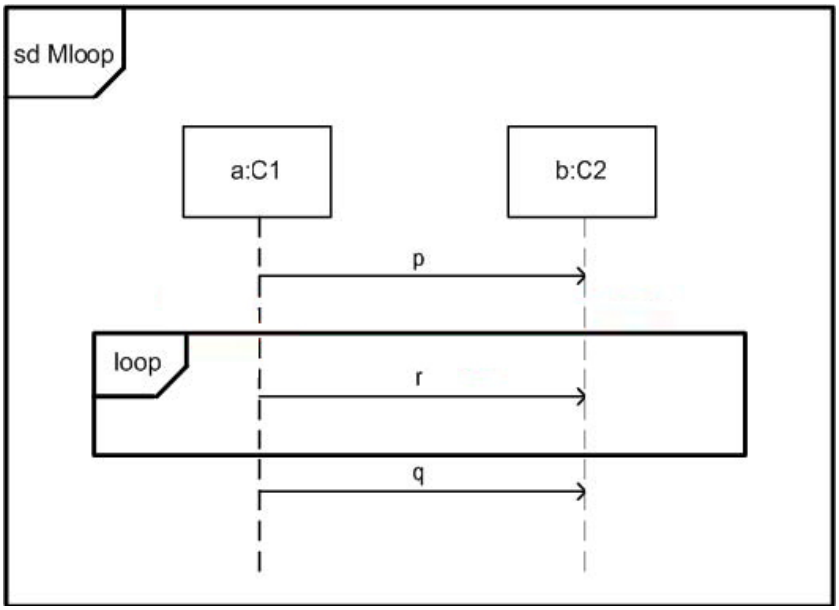

QUESTION 51
Assume !p denotes sending of p, ?p the reception of p. In the exhibit, what traces are valid? (Choose three)
Exhibit:

A. <!p, ?p, !q, ?q>
B. <!p, ?p, !r, !r, ?r, ?r, !q, ?q>
C. <!p, !r, ?p, ?r, !r, !q, ?r, ?q>
D. <!p, !r, ?p, ?r, !r, ?r, !r, ?r, !q, ?q>
E. <!p, ?p, !r, ?r, !r, !q, ?r, ?q>
F. <!p, !r, ?p, ?r, !r, ?r, !r, ?q, !r, ?q>

Answer: A,B,D

QUESTION 52
What kind of class is the Device class?

A. Hardware
B. ExecutionEnvironment
C. Association
D. Installation
E. Node

Answer: E

QUESTION 53
In the exhibit, how many of the arrows must provide values for the outgoing arrow to be given a value?
Exhibit:

To Read the **Whole Q&As**, please purchase the **Complete Version** from **Our website**.

Trying our product !

★ **100%** Guaranteed Success

★ **100%** Money Back Guarantee

★ **365 Days** Free Update

★ **Instant Download** After Purchase

★ **24x7** Customer Support

★ Average **99.9%** Success Rate

★ More than **69,000** Satisfied Customers Worldwide

★ Multi-Platform capabilities - **Windows, Mac, Android, iPhone, iPod, iPad, Kindle**

Need Help

Please provide as much detail as possible so we can best assist you.

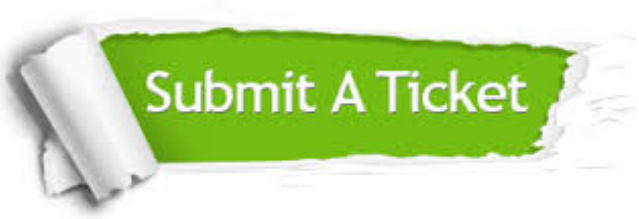

To update a previously submitted ticket:

One Year Free Update

Free update is available within One Year after your purchase. After One Year, you will get 50% discounts for updating. And we are proud to boast a 24/7 efficient Customer Support system via Email.

Money Back Guarantee

To ensure that you are spending on quality products, we provide 100% money back guarantee for 30 days from the date of purchase.

Security & Privacy

We respect customer privacy. We use McAfee's security service to provide you with utmost security for your personal information & peace of mind.

Guarantee & Policy | Privacy & Policy | Terms & Conditions

Any charges made through this site will appear as Global Simulators Limited.
All trademarks are the property of their respective owners.

Copyright © 2004-2015, All Rights Reserved.